Name: _____

Date: _____

Time: ____ : ____ - ____ : ____

Count the animals and add them.

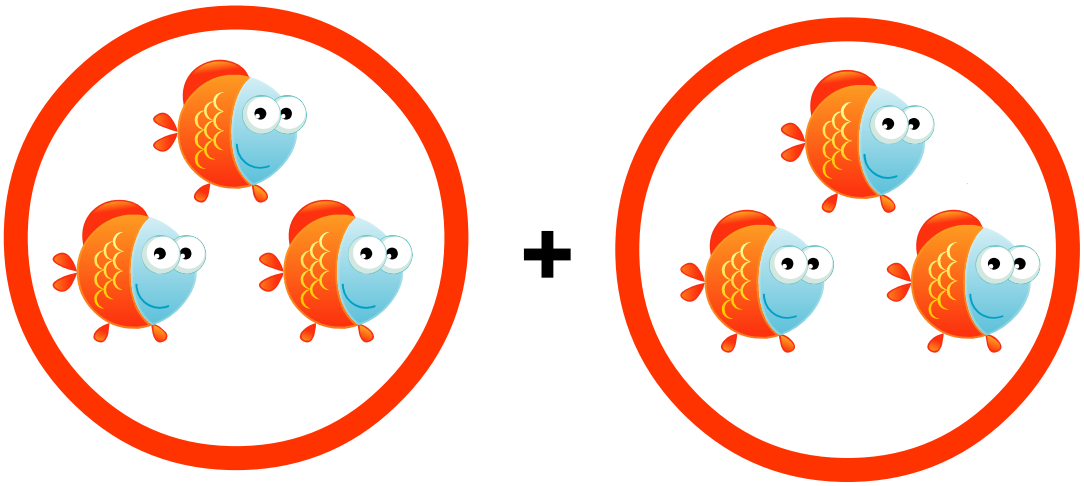

+ = 6

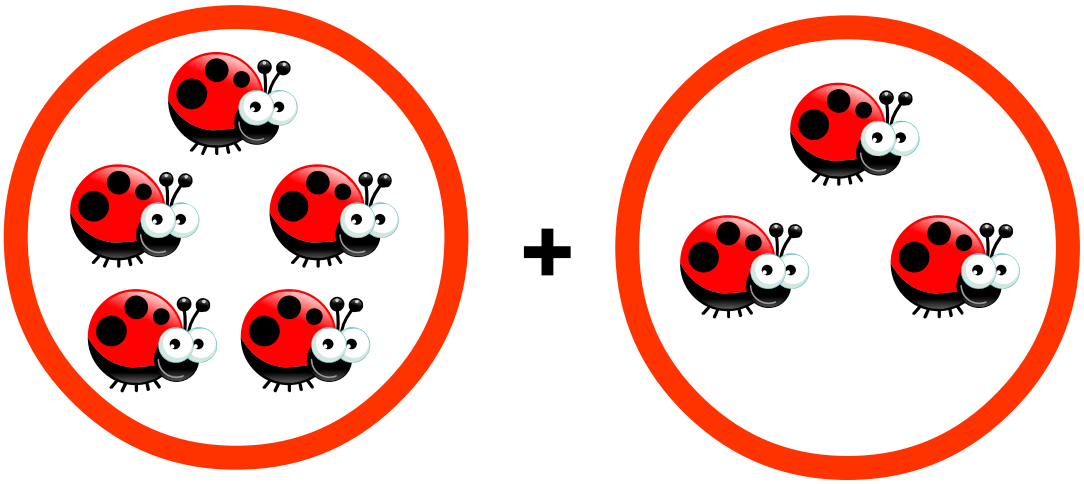

+ = 8

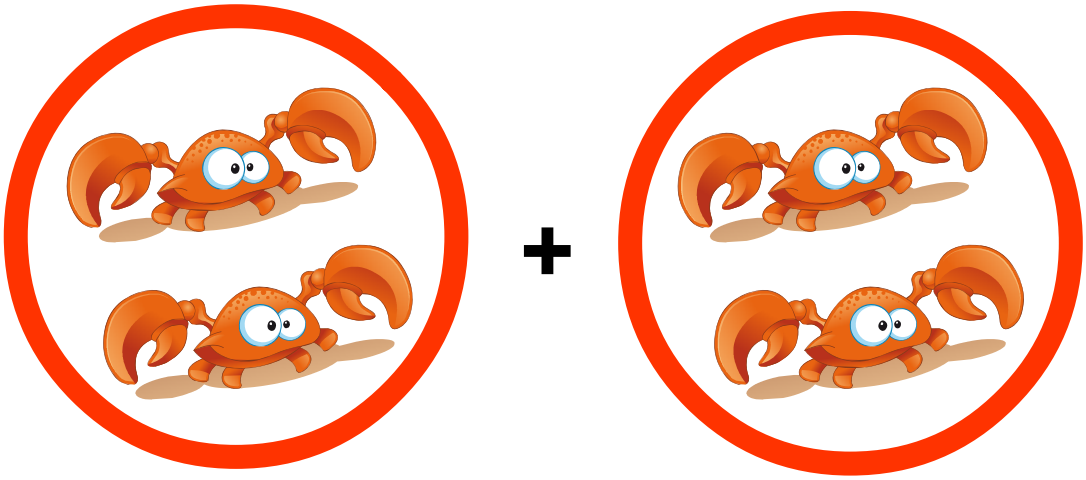

+ = 4

Copyright © Turtlediary.com. All rights reserved www.turtlediary.com