Name: _____

Date: _____

Time: ____ : ____ - ____ : ____

Subtract to find each difference.

1	2	3	4	5	6	7	8	9	10

8 - 1	= 7	7 - 1	= 6
9 - 5	= 4	6 - 1	= 5
7 - 2	= 5	4 - 3	= 1
6 - 3	= 3	7 - 6	= 1
8 - 5	= 3	9 - 4	= 5

Copyright © Turtlediary.com. All rights reserved www.turtlediary.com