Name: _____

Date: _____

Time: ____ : ____ - ____ : ____

Draw the hands on the face of each clock to match the time given.

- **The short hand (⟶) is for hours.**
- **The long hand (⟶) is for minutes.**

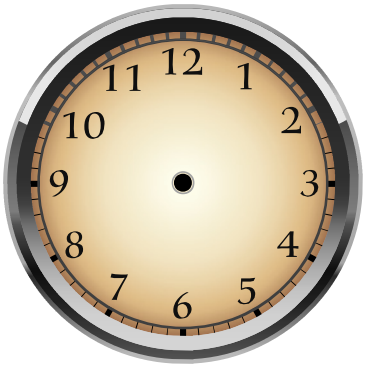

06 : 15

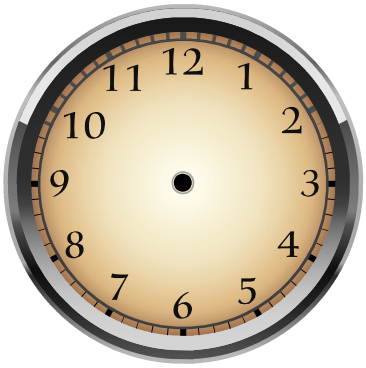

01 : 45

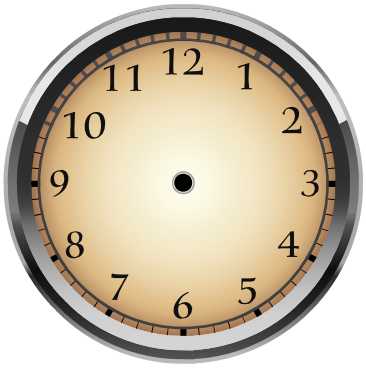

09 : 30

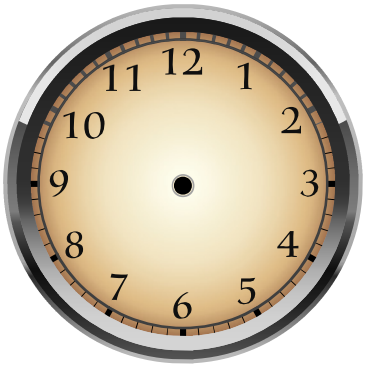

08 : 00

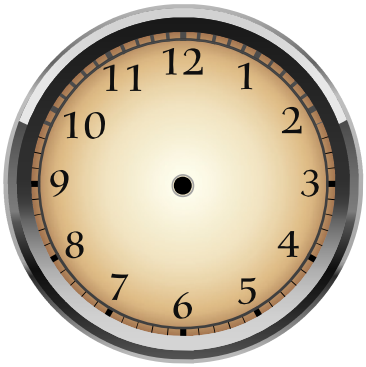

10 : 25

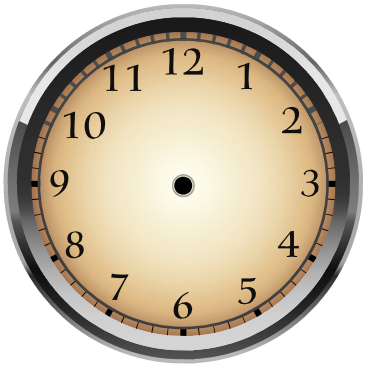

06 : 45

Copyright © Turtlediary.com. All rights reserved www.turtlediary.com