Name: _____

Date: _____

Time: ____ : ____ - ____ : ____

Write down the fraction that shows what part of each set is colored.

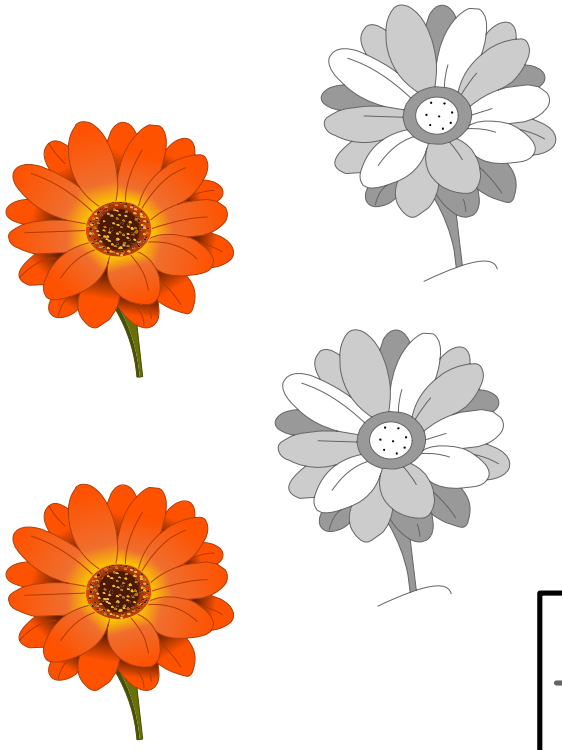

$\frac{2}{4}$

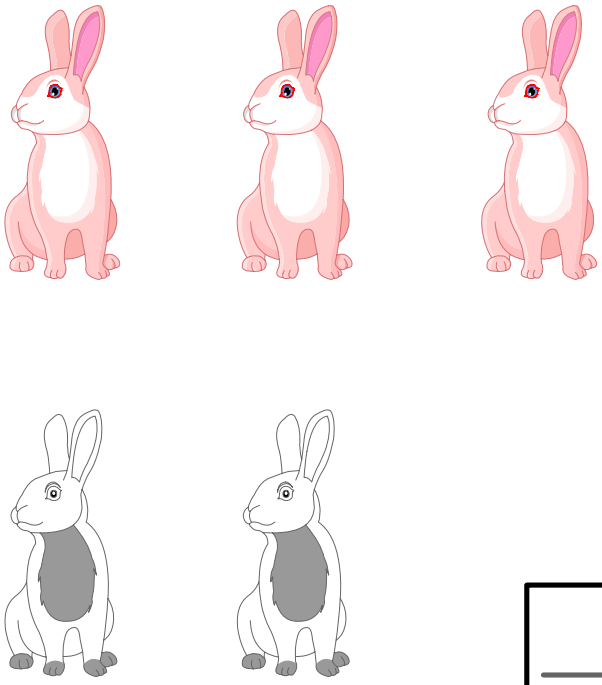

$\frac{\quad}{\quad}$

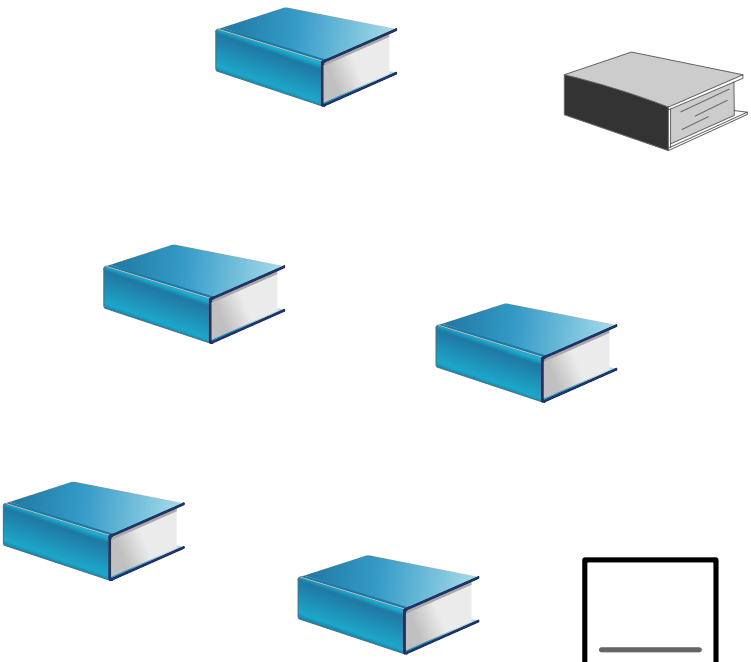

$\frac{\quad}{\quad}$

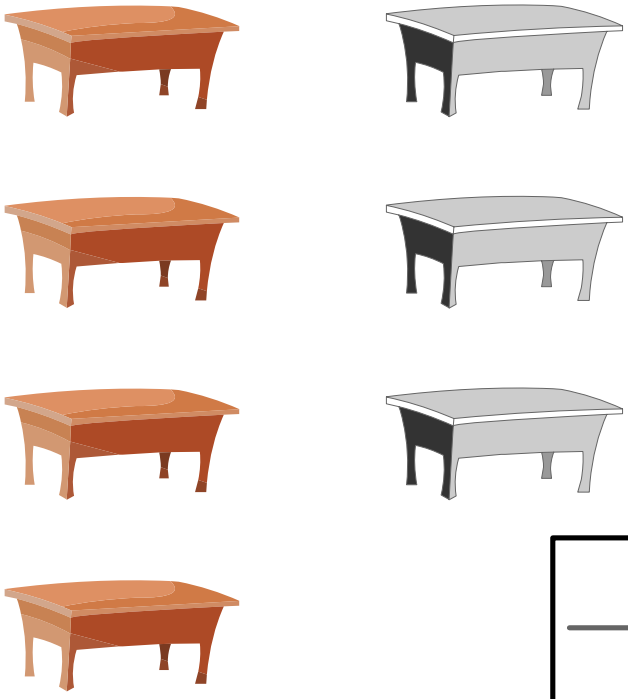

$\frac{\quad}{\quad}$

Copyright © Turtlediary.com. All rights reserved www.turtlediary.com