Name: _____

Date: _____

Time: ____ : ____ - ____ : ____

Subtract to find each difference.

1	2	3	4	5	6	7	8	9	10

10 - 5 = ☐	10 - 2 = ☐
3 - 3 = ☐	8 - 5 = ☐
9 - 3 = ☐	5 - 5 = ☐
6 - 5 = ☐	5 - 1 = ☐
8 - 6 = ☐	3 - 2 = ☐

Copyright © Turtlediary.com. All rights reserved www.turtlediary.com