Name: _____

Date: _____

Time: ____ : ____ - ____ : ____

Write down the correct answer.

3 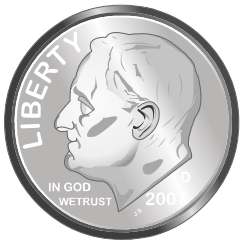 = 30 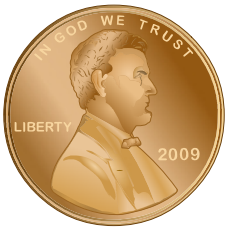

10 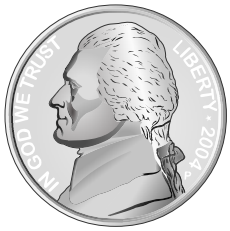 = 5 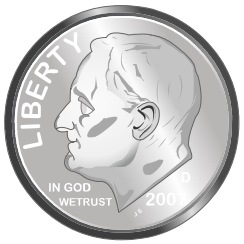

50 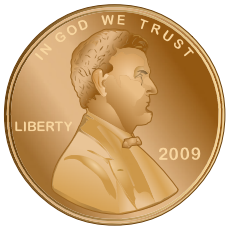 = 2 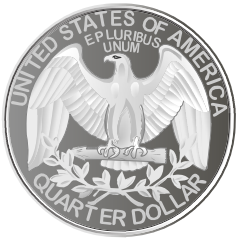

3 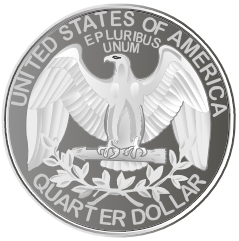 = 15 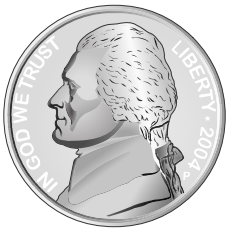

5 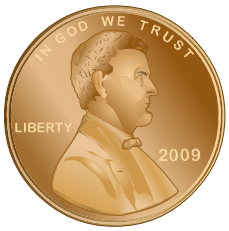 = 1 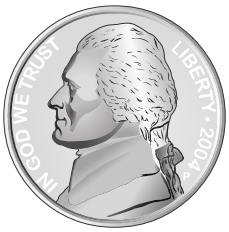

Copyright © Turtlediary.com. All rights reserved www.turtlediary.com